Subtraction of Integers

Grade 6 Number Line Worksheet

Date:_____ Name:_____

LET'S MAKE LEARNING FUN

Example 1:

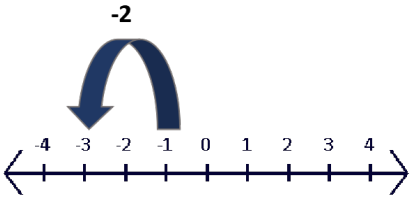

$-1 - 2 = -3$

Example 2:

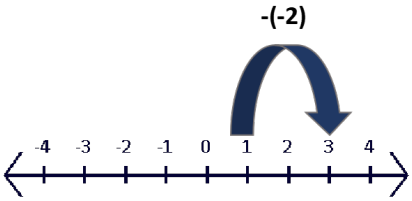

$1 - (-2) = 3$

1. Find the sum using the number line provided.

   a.

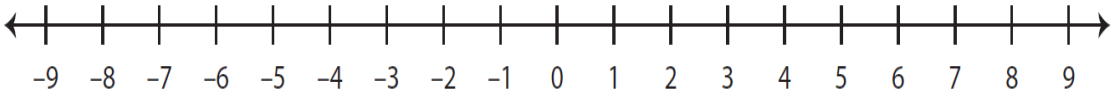

$-8 - (-3) =$ _____

   b.

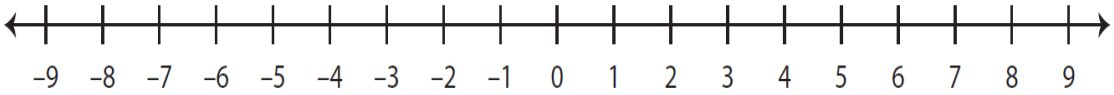

$-6 - 2 =$ _____

   c.

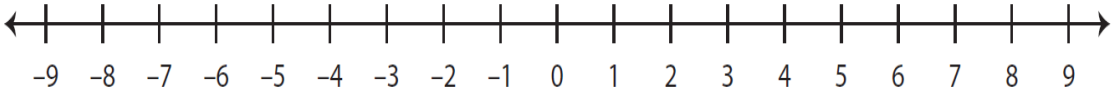

$-2 - 1 =$ _____

   d.

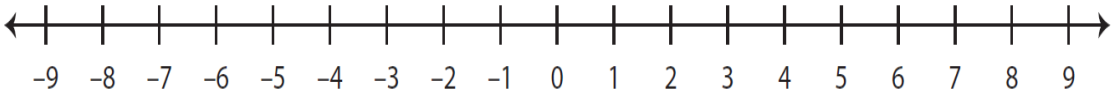

$2 - (-2) =$ _____

Subtraction of Integers

Grade 6 Number Line Answer Sheet

Example 1:

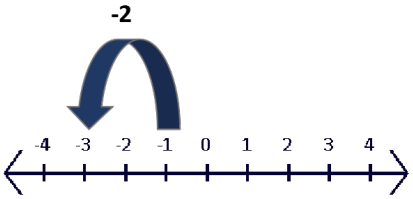

$-1 - 2 = -3$

Example 2:

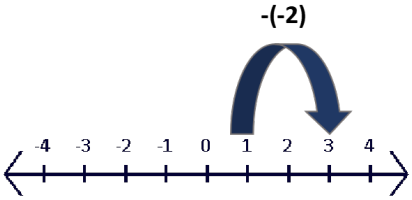

$1 - (-2) = 3$

1. Find the sum using the number line provided.

a.

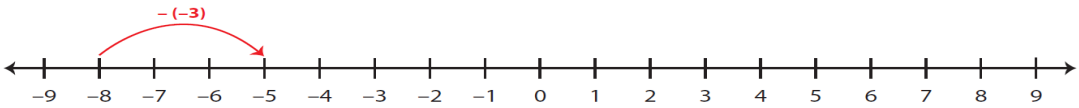

$-8 - (-3) =$ -5

b.

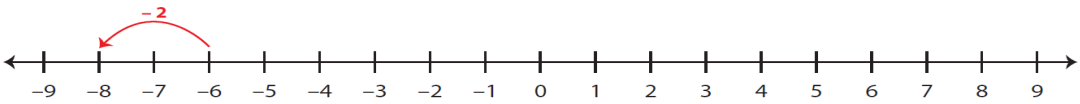

$-6 - 2 =$ -8

c.

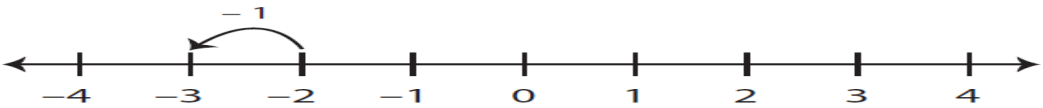

$-2 - 1 =$ -3

d.

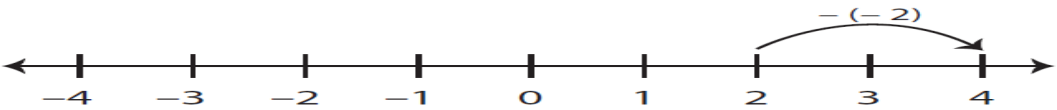

$2 - (-2) =$ 4