Subtraction of Integers

Grade 6 Number Line Worksheet

Date:_____ Name:_____

LET'S MAKE LEARNING FUN

Example 1:

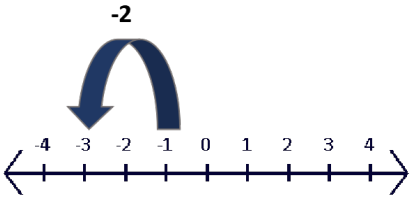

$-1 - 2 = -3$

Example 2:

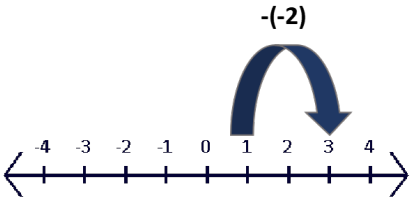

$1 - (-2) = 3$

1. Find the sum using the number line provided.

   a.

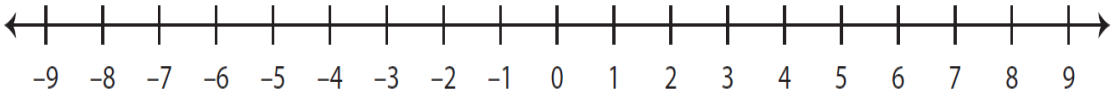

$0 - (-7) =$ _____

   b.

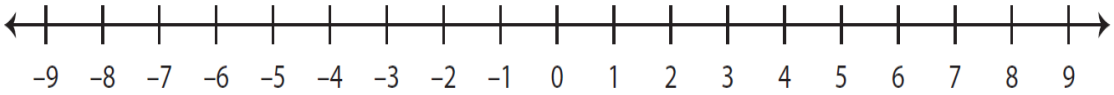

$-8 - (-3) =$ _____

   c.

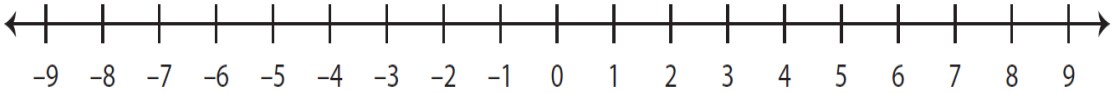

$5 - 4 =$ _____

   d.

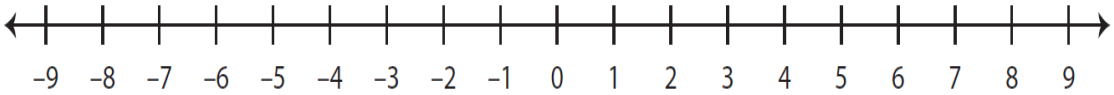

$1 - 10 =$ _____

Subtraction of Integers

Grade 6 Number Line Answer Sheet

Example 1:

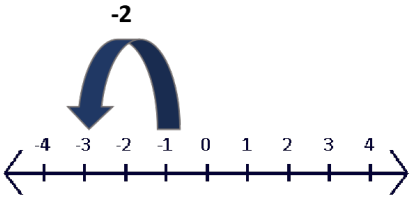

$-1 - 2 = -3$

Example 2:

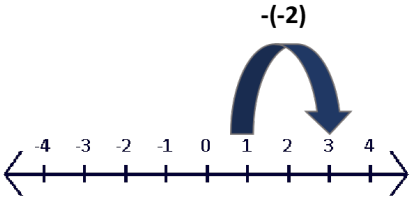

$1 - (-2) = 3$

1. Find the sum using the number line provided.

a.

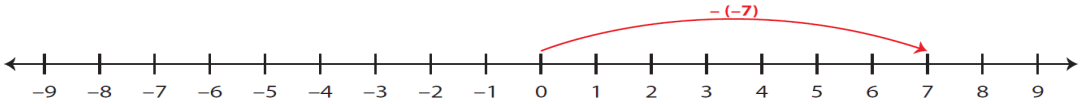

$0 - (-7) =$ 7

b.

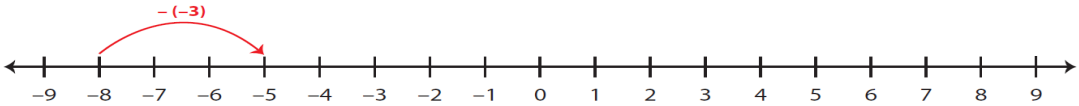

$-8 - (-3) =$ -5

c.

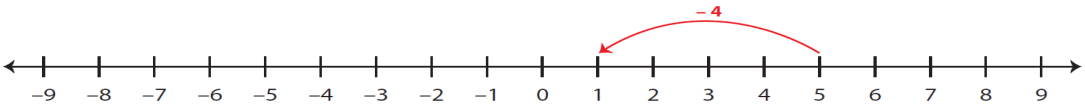

$5 - 4 =$ 1

d.

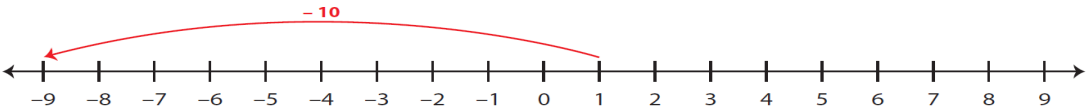

$1 - 10 =$ -9