Reflections (flips)

Grade 4 Geometry Worksheet

Date:_____ Name:_____

LET'S MAKE LEARNING FUN

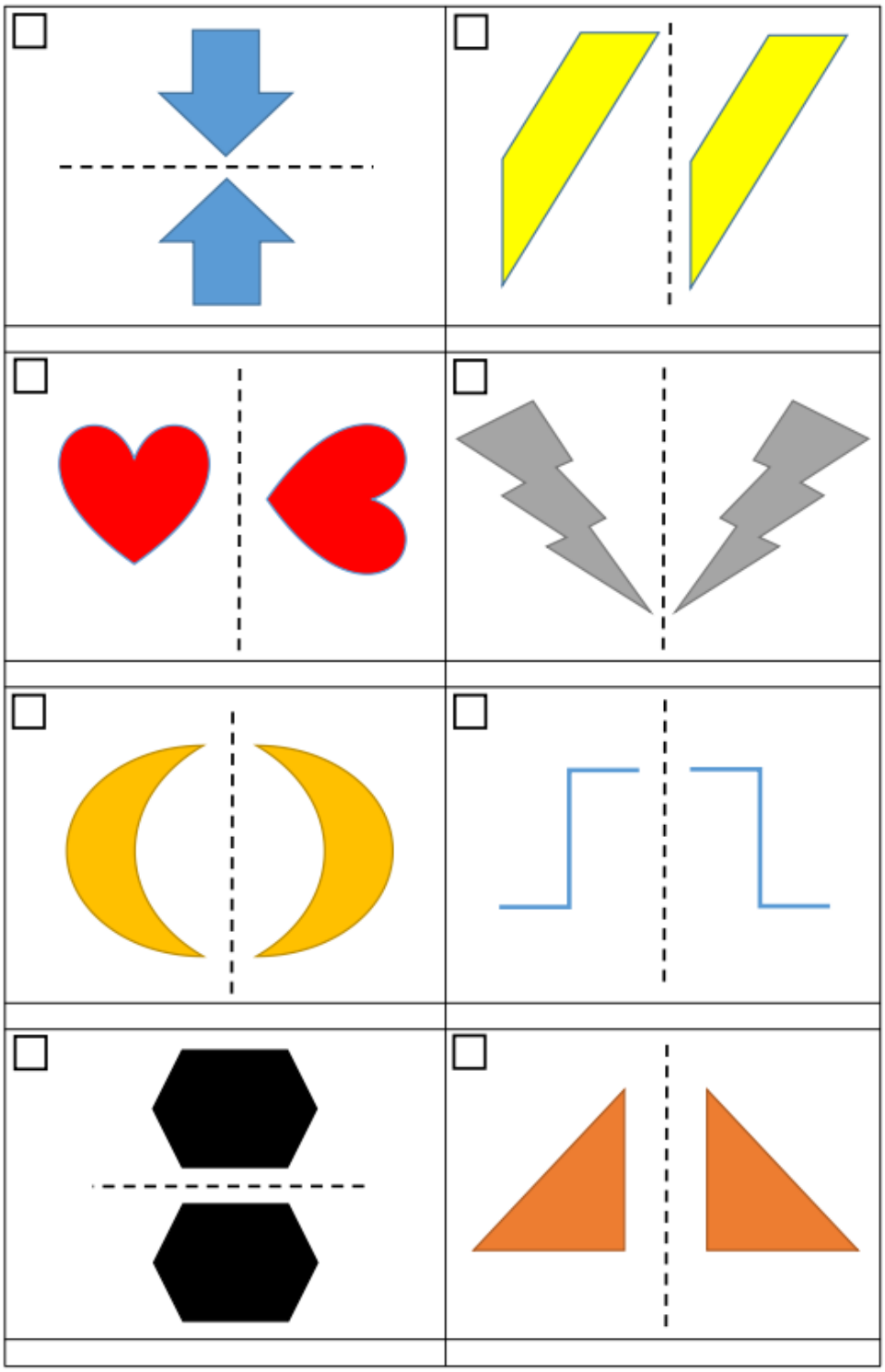

Check the boxes that show reflections.

Answers – Reflections (flips)

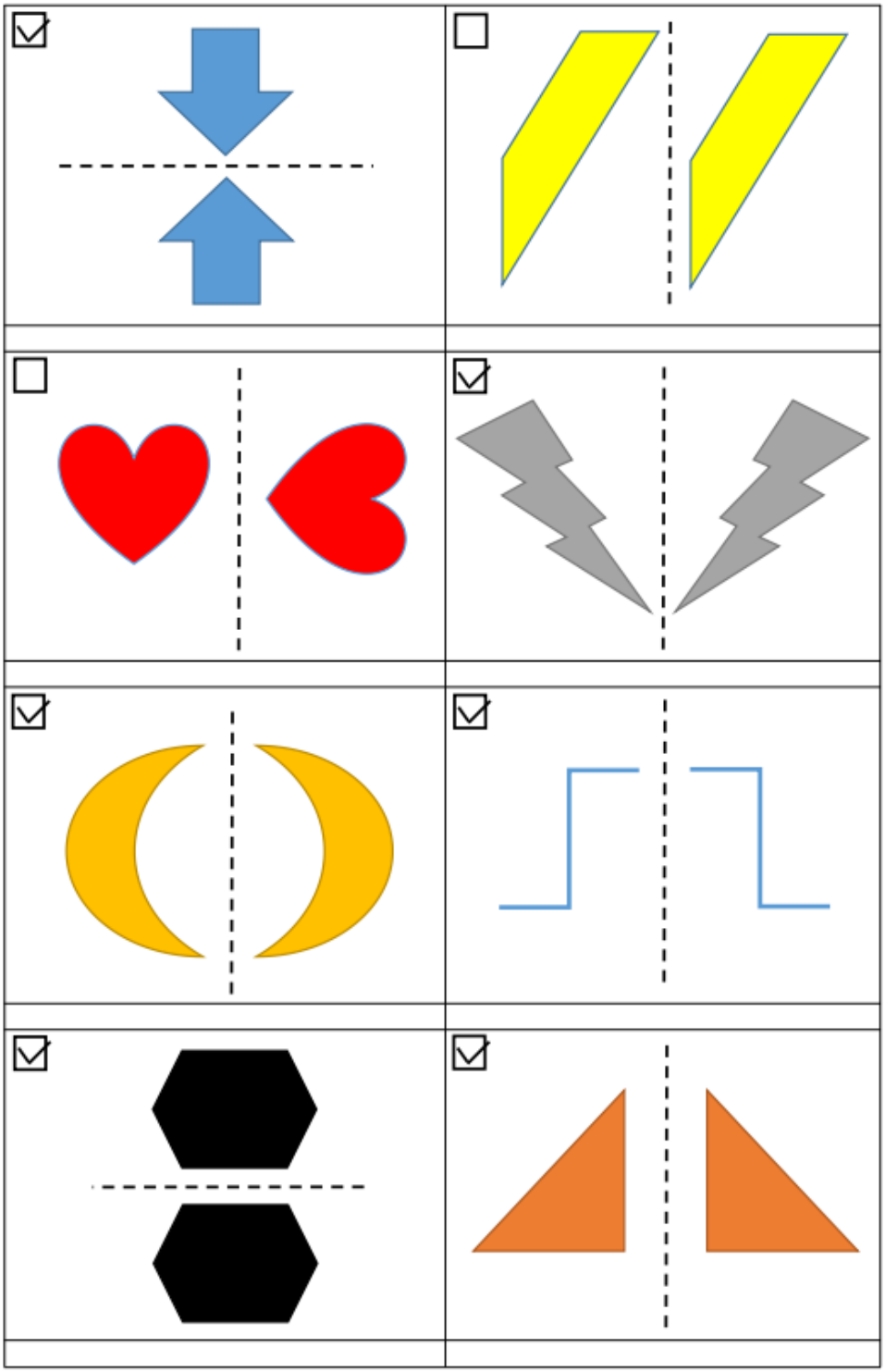

Notice that: A reflection is a shape or pattern that is reflected in a line of symmetry. It has the same size and shape as the original shape, but is flipped.